






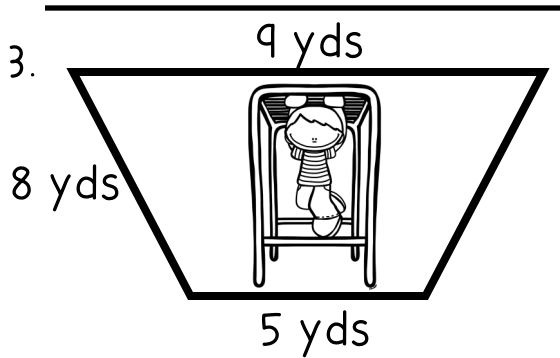


Name: _____

Date: _____

Perimeter Playground



DIRECTIONS: Find the perimeter of each figure below.




Name: _____

Date: _____


Perimeter Playground - Answer Key

DIRECTIONS: Find the perimeter of each figure below.

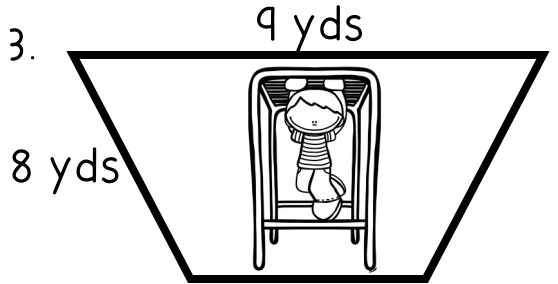


24 ft

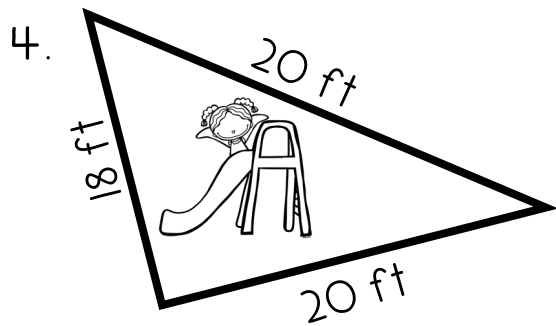
64 ft




46 ft




30 yds




58 ft




107 ft



99 ft



88 ft



88 ft