COLUMBIANA PROJECT
Playground
LETS BRING FUN BACK TO FUNLAND

Determine Area and Perimeter

NAME_____ Date _____

Item	Dimensions	Find the Area	Find the Perimeter
Slide 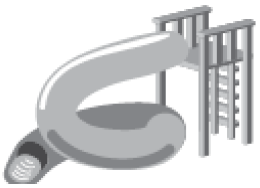	8 feet by 16 feet		
Swing 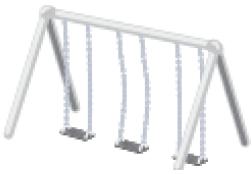	15 feet by 10 feet		
Picnic Table 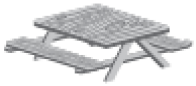	6 feet by 6 feet		
Climbing Net 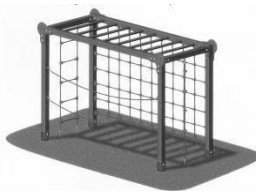	4 feet by 8 feet		
Sand box 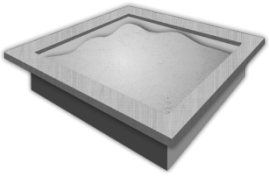	8 feet by 8 feet		
Seesaw 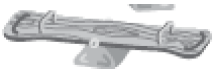	3 feet by 12 feet		
Superdome 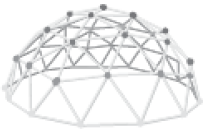	15 feet Diameter		